Half and Quarter Hours

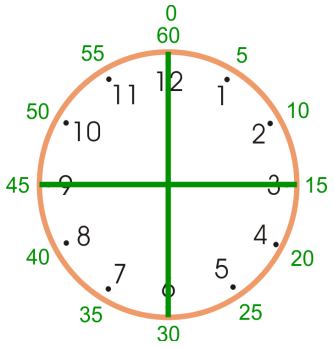

Imagine the clock face divided into four parts, or *quarters*. The word "quarter" means a fourth part.

Recall that one hour is 60 minutes. So then, each quarter of an hour is **15 minutes.**

Since 15 minutes is a quarter of an hour, the time 6:15 can also be said as "**quarter after 6**" or "quarter past 6".

Similarly, the time 5:45 can also be said as "**quarter till 6**". It means a quarter of an hour, or 15 minutes, before 6 o'clock.

Remember also "half past." For example, 6:30 is "half past 6". It means a half-hour past or after 6 o'clock.

1 hour = 60 minutes
1/2 hour = 30 minutes
1/4 hour = 15 minutes

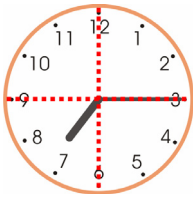

a quarter after 7

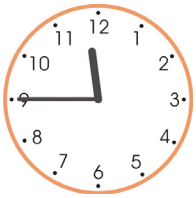

a quarter till 12

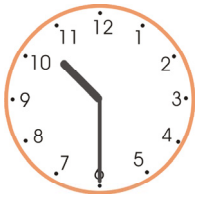

half past 10

1. Write the time in the standard way. Then match a clock with each given time.

a.

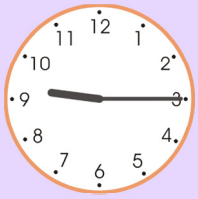

a quarter after 8

_____ : _____

b.

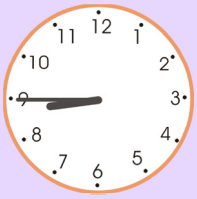

a quarter till 9

_____ : _____

c.

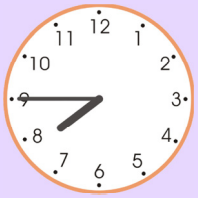

a quarter after 9

_____ : _____

d.

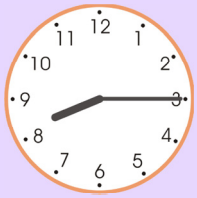

a quarter till 8

_____ : _____

2. Fill in the missing words or numbers.

a. 8:15	**b.** 4:45	**c.** _____ : _____
a quarter after _____	a quarter _____ ____	a quarter till 12

Sample worksheet from
https://www.mathmammoth.com

3. Write the time using “a quarter after,” or “a quarter till”.

a. 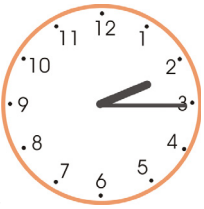 a quarter *after* 2	**b.** 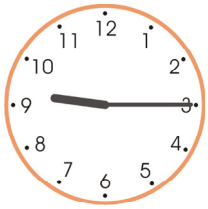 a quarter _____ _____
c. 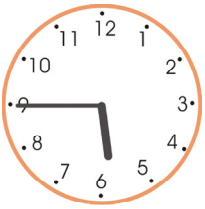 a quarter _____ _____	**d.** 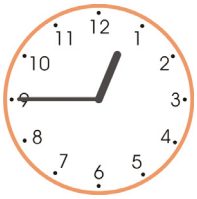 a quarter _____ _____

4. Match the times.

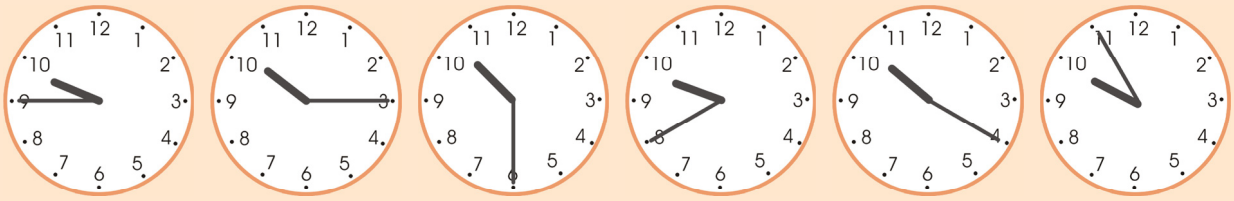

20 after 10 | a quarter till 10 | 20 till 10

half past 10 | a quarter after 10 | 5 till 10

5. Write the time in the standard way, as in the example.

a. a quarter after 8 8 : 15	**b.** 10 till 7 _____ : _____	**c.** 25 after 3 _____ : _____	**d.** half past 5 _____ : _____
e. a quarter till 5 _____ : _____	**f.** 25 till 6 _____ : _____	**g.** a quarter till 9 _____ : _____	**h.** 5 past 7 _____ : _____
i. a quarter till 12 _____ : _____	**j.** a quarter after 6 _____ : _____	**k.** 5 till 11 _____ : _____	**l.** 20 till 9 _____ : _____

Sample worksheet from
https://www.mathmammoth.com

6. **a.** Mom started cooking rice at a quarter after 5. It needs to cook for 30 minutes. When will it be ready?

b. A rain storm lasted half an hour, starting at a quarter till 2. When did it end?

c. The class ends at 2 o'clock. As of now, there are still 15 minutes left of class time. What time is it now?

7. Write the time using "a quarter after", "a quarter till", "half past", or "o'clock."

a. 7:30	**b.** 5:15
c. 5:45	**d.** 9:45
e. 12:15	**f.** 12:30
g. 11:45	**h.** 7:45

Puzzle Corner

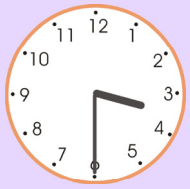

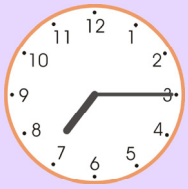

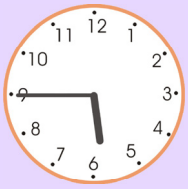

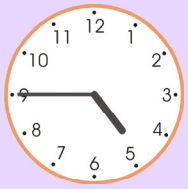

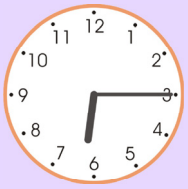

What time is it *a half-hour later* than what the clock shows? Match each clock with a time a half-hour later.

Time now:

Half-hour later: a quarter after 5 | 4 o'clock | a quarter after 6 | a quarter till 8 | a quarter till 7

Sample worksheet from https://www.mathmammoth.com