Contents

Foreword 6

Chapter 1: Some Old, Some New

Skills Review 1 7
Skills Review 2 8
Skills Review 3 9
Skills Review 4 10
Skills Review 5 11
Skills Review 6 12
Skills Review 7 13
Skills Review 8 14
Skills Review 9 15

Chapter 2: Clock

Skills Review 10 16
Skills Review 11 17
Skills Review 12 18
Skills Review 13 19
Skills Review 14 20
Skills Review 15 21
Skills Review 16 22
Skills Review 17 23

Chapter 3: Addition and Subtraction Facts Within 0-18

Skills Review 18 24
Skills Review 19 25
Skills Review 20 26
Skills Review 21 27
Skills Review 22 28
Skills Review 23 29
Skills Review 24 30
Skills Review 25 31
Skills Review 26 32
Skills Review 27 33

Sample worksheet from
www.mathmammoth.com

Skills Review 28 34
Skills Review 29 35
Skills Review 30 36
Skills Review 31 37
Skills Review 32 38
Skills Review 33 39
Skills Review 34 40

Chapter 4: Regrouping in Addition
Skills Review 35 41
Skills Review 36 42
Skills Review 37 43
Skills Review 38 44
Skills Review 39 45
Skills Review 40 46
Skills Review 41 47
Skills Review 42 48
Skills Review 43 49

Chapter 5: Geometry and Fractions
Skills Review 44 50
Skills Review 45 51
Skills Review 46 52
Skills Review 47 53
Skills Review 48 54
Skills Review 49 55
Skills Review 50 56
Skills Review 51 57

Chapter 6: Three-Digit Numbers
Skills Review 52 58
Skills Review 53 59
Skills Review 54 60
Skills Review 55 61
Skills Review 56 62
Skills Review 57 63
Skills Review 58 64
Skills Review 59 65

Sample worksheet from
www.mathmammoth.com

Chapter 7: Measuring

Skills Review 60 66
Skills Review 61 67
Skills Review 62 68
Skills Review 63 69
Skills Review 64 70
Skills Review 65 71
Skills Review 66 72
Skills Review 67 73

Chapter 8: Regrouping in Addition and Subtraction

Skills Review 68 74
Skills Review 69 75
Skills Review 70 76
Skills Review 71 77
Skills Review 72 78
Skills Review 73 79
Skills Review 74 80
Skills Review 75 81
Skills Review 76 82

Chapter 9: Money

Skills Review 77 83
Skills Review 78 84
Skills Review 79 85
Skills Review 80 86
Skills Review 81 87

Chapter 10: Exploring Multiplication

Skills Review 82 88
Skills Review 83 89
Skills Review 84 90
Skills Review 85 91

Printable Cut-out Shapes 93

Sample worksheet from
www.mathmammoth.com

Foreword

Math Mammoth Grade 2 Skills Review Workbook has been created to complement the lessons in *Math Mammoth Grade 2* complete curriculum. It gives the students practice in reviewing what they have already studied, so the concepts and skills will become more established in their memory.

These review worksheets are designed to provide a spiral review of the concepts in the curriculum. This means that after a concept or skill has been studied in the main curriculum, it is then reviewed repeatedly over time in several different worksheets of this book.

This book is divided into chapters, according to the corresponding chapters in the *Math Mammoth Grade 2* curriculum. You can choose exactly when to use the worksheets within the chapter, and how many of them to use. Not all students need all of these worksheets to help them keep their math skills fresh, so please vary the amount of worksheets you assign your student(s) according to their needs.

Each worksheet is designed to be one page, and includes a variety of exercises in a fun way without becoming too long and tedious.

The answer key is separate and included in the zip file download.

I wish you success in teaching math!

Maria Miller, the author

Sample worksheet from
www.mathmammoth.com

(This page intentionally left blank.)

Sample worksheet from
www.mathmammoth.com

Skills Review 33

1. Starting at the top, find the **odd** numbers and color a path through the maze.

7	12	2	10	4
16	19	10	14	6
8	11	18	22	16
13	28	20	18	4
10	25	16	12	24
22	31	50	30	32
36	24	39	36	28
42	46	43	40	46
72	41	46	48	42
53	50	48	56	54

2. Find the missing numbers.

a. 6 + ☐ = 14

b. ☐ – 8 = 5

c. 13 – ☐ = 9

d. 9 + ☐ = 14

e. ☐ + 7 = 14

3. Solve these subtractions by thinking of the DISTANCE between two numbers.

a. 20 – 17 = _____	**b.** 97 – 92 = _____	**c.** 67 – 65 = _____

4. Solve the word problems.

a. On a nature hike, Mariah collected 9 rocks, 9 flowers, and 2 pine cones. Aaron collected 8 pine cones, 4 rocks, and 7 feathers.

Who collected more items? How many more?

b. Jim started putting a puzzle together at 2:30 and finished at 5:00. How long did it take him to put together the puzzle?

An hour and a half later, Jim had pizza for supper. What time did Jim eat supper?

Sample worksheet from
www.mathmammoth.com

Skills Review 34

1.

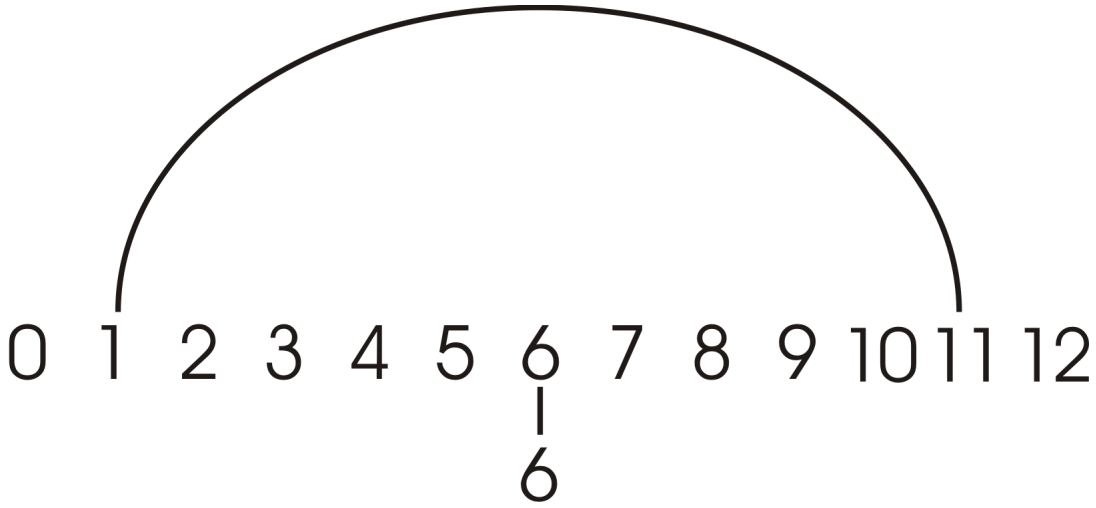

Fill and color the number rainbow. Then practice the subtraction problems.

12 – 8 = ☐ 12 – 3 = ☐ 12 – 4 = ☐ 12 – 9 = ☐

12 – 6 = ☐ 12 – 10 = ☐ 12 – 7 = ☐ 12 – 5 = ☐

2. Add 8 to each number on the bottom. Notice the pattern!

6	12	18	24	30	36	42	48	54	60	66

3. Write the time using the expressions "past" or "till."

a. 8:35 _____

b. 11:20 _____

4. First, subtract to the previous whole ten. Then, subtract some more.

a. 61 − 8 / \ 61 − ____ − ____ = _____	**b.** 43 − 7 / \ 43 − ____ − ____ = _____	**c.** 82 − 9 / \ 82 − ____ − ____ = _____

Sample worksheet from
www.mathmammoth.com

Skills Review 35

1. Find the missing numbers.

a.	7 + _____ = 10
b.	44 + _____ = 50
c.	12 + _____ = 20
d.	33 + _____ = 40

2. Find one-half of the given numbers.

$\frac{1}{2}$ of 24 is _____.

$\frac{1}{2}$ of 18 is _____.

$\frac{1}{2}$ of 14 is _____.

$\frac{1}{2}$ of 30 is _____.

$\frac{1}{2}$ of 32 is _____.

3.

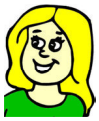

Solve the puzzle to find out what Laura got for her birthday.

9 + 4 15 – 7 6 + 9 8 + 8 14 – 6 5 + 7 8 + 9

____ ____ ____ ____ ____ ____ ____

13 – 6 17 – 8 7 + 7 14 – 3 6 + 8 6 + 6 7 + 10

____ ____ ____ ____ ____ ____ ____

Key:

L	P	I	R	C	Y	U	A	E	B
12	8	9	16	14	11	15	13	17	7

4. Solve the word problems.

a. At 8:30, Bruce started painting the shed.
It took him four and a half hours to paint it.
What time did he finish?

b. Gwen had $57. Then, she bought a doll for $14 and a sticker book for $4.
How much money does she have left?

Sample worksheet from
www.mathmammoth.com

Skills Review 36

1. Complete the next ten.

a. 73 + ____ = _____	**b.** 41 + ____ = _____	**c.** 95 + ____ = _____

2. Subtract.

a. 15 – 6 = _____	**b.** 17 – 9 = _____	**c.** 16 – 7 = _____
d. 18 – 9 = _____	**e.** 15 – 7 = _____	**f.** 17 – 8 = _____

3. Harmony peeled 19 potatoes to make a big pot of potato soup and thought she was finished, but then her mom brought in 8 more potatoes that had been "hiding" in the back of the fridge. How many potatoes did she have to peel, in total?

4. **a.** Skippy Squirrel buried 33 acorns in the woods and Squeaky Squirrel buried 29. How many more acorns did Skippy Squirrel bury than Squeaky Squirrel?

   b. Uh oh! Squeaky Squirrel can only remember where he buried 19 of his acorns. How many of his acorns did he lose?

5. Put the letters in order to make a word. The first letter of your new word is "C."

B	E	O	A	C	I	T	L	N	R	E
5th	2nd	10th	7th	1st	9th	8th	3rd	11th	6th	4th
___	___	___	___	___	___	___	___	___	___	___

6. Fill in the missing dates in the table. Use the calendar to help!

Date 2 weeks ago	Date now	Date 2 weeks later
	November 23	

Sample worksheet from
www.mathmammoth.com

Skills Review 37

1.

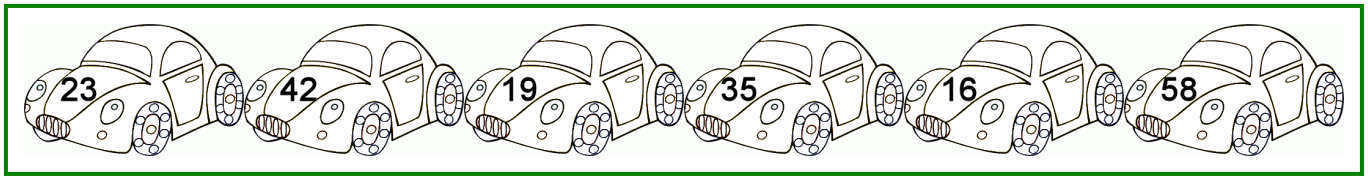

If the number is even, color the car blue. If the number is odd, color the car red.

2. Justin built a tower using 87 building blocks.
Oh no! Justin's pet goat, Peter, came and licked the tower, and 30 of the blocks fell down.
How many blocks are still standing?

3. Write the time that the clock shows, and the time 10 minutes later.

	a. 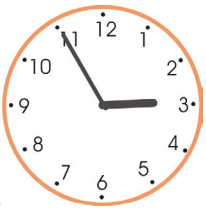 _____ : _____	**b.** 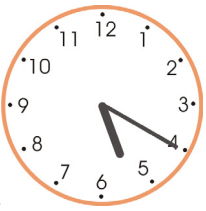 _____ : _____
10 min. later →	_____ : _____	_____ : _____

4. Add or subtract.

a. 5 + ____ = 11

8 + ____ = 12

b. ____ + 3 = 12

____ + 7 = 11

c. 12 – ____ = 5

11 – ____ = 2

5. Draw the lines to show the additions on the number line.

a.

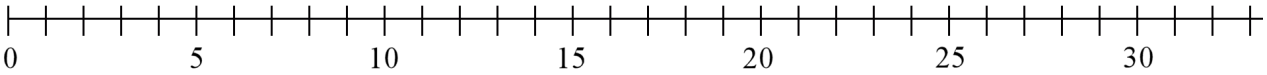

17 + 9 = _____

b.

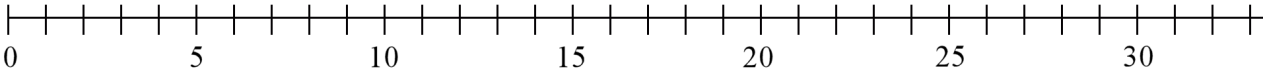

16 + 15 = _____

Sample worksheet from
www.mathmammoth.com

Skills Review 38

1. Add. Compare the problems.

a. 9 + 7 = _____	
69 + 7 = _____	
b. 9 + 4 = _____	
49 + 4 = _____	

2. Write the time an hour later, and then another half-hour later. Use numbers.

Now it is:	**a.** 12:30	**b.** 4:00
An hour later, it is:		
Plus a half-hour later, it is:		

3. Write < , > , or = .

a. 74 + 7 ☐ 74 + 9 **b.** 30 – 5 ☐ 30 – 8 **c.** $\frac{1}{2}$ of 18 ☐ 9

4. **a.** Caleb had too many hats! He gave half of his hats to his friend Corey, and then he had 15 hats left. How many hats did Caleb have originally?

b. Caleb still had too many hats! He gave 6 hats to the mailman. How many hats does Caleb have now?

5.

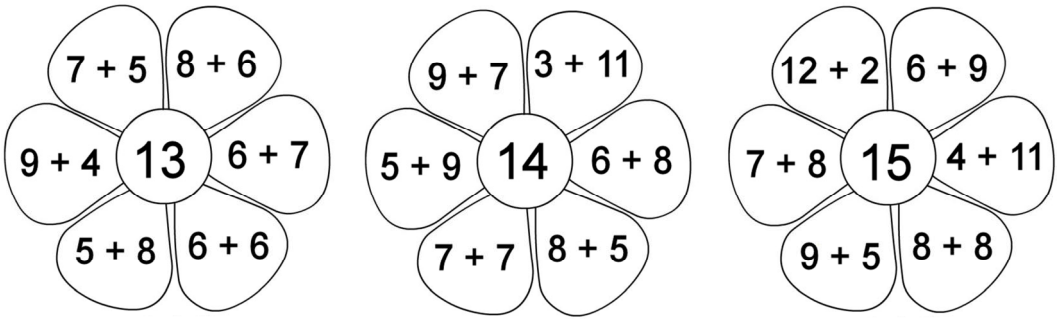

Add in your head and color if the sum equals the number in the middle of the flower.

6. Find the differences.

a. The difference between 70 and 67	**b.** The difference between 100 and 96

Sample worksheet from
www.mathmammoth.com

Skills Review 39

1. Let's say it is March now. How many months is it…

…until July? _____ …until October? _____ …until December? _____

2. Add.

a. 17 + 9 = _____	**b.** 36 + 5 = _____	**c.** 78 + 7 = _____

3. Find the pattern and continue it.

a. 64 – 10 = _____

64 – 20 = _____

64 – ____ = _____

64 – ____ = _____

64 – ____ = _____

64 – ____ = _____

4. Add or subtract.

a. 17 – 8 = _____
b. 9 + _____ = 18
c. _____ – 7 = 8
d. 6 + 11 = _____
e. 14 – _____ = 5
f. 7 + _____ = 16

5. Solve the word problems.

a. On Friday, Daren ordered a book online and it arrived five days later. What day of the week did it arrive?

b. Grace got up at 7:30 this morning. What time did she go to sleep if she slept 8 hours?

Tomorrow morning, Grace has to get up an hour and and a half earlier than she did today. What time will that be?

Sample worksheet from
www.mathmammoth.com

Skills Review 40

1.

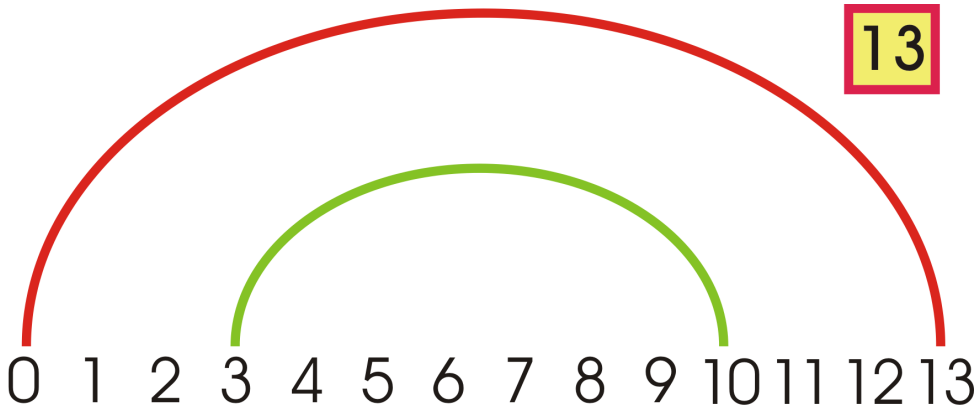

Fill in and color the number rainbow. Then practice the subtractions.

13 – 7 = ☐ 13 – 4 = ☐ 13 – 9 = ☐ 13 – 10 = ☐

13 – 5 = ☐ 13 – 6 = ☐ 13 – 11 = ☐ 13 – 8 = ☐

2. How many hours is it?

from	12 midnight	5 AM
to	12 noon	3 PM
hours		

3. Divide these shapes into two halves. Then color one half.

a. 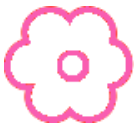 **b.** 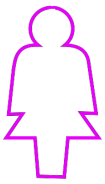 **c.** 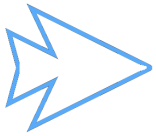

4. Add. Regroup if you can make a new ten from the ones.

a. 36 + 15 = ____ **b.** 43 + 45 = ____ **c.** 57 + 28 = ____ **d.** 79 + 16 = ____ **e.** 64 + 26 = ____

5. Solve the problem. Write a number sentence, not just the answer.

Seth had $28. Then the neighbor paid him $7 for walking the dog. How much money does he have now?

Sample worksheet from
www.mathmammoth.com

Skills Review 41

1. Fill in the missing dates in the table. Use the calendar to help!

Date 1 week ago	Date now	Date 1 week later
	August 26	

2. Add.

a.
$$\begin{array}{r} 47 \\ 25 \\ +\ 14 \\ \hline \end{array}$$

b.
$$\begin{array}{r} 72 \\ 8 \\ +\ 36 \\ \hline \end{array}$$

c.
$$\begin{array}{r} 53 \\ 79 \\ +\ 34 \\ \hline \end{array}$$

d.
$$\begin{array}{r} 15 \\ 69 \\ +\ 73 \\ \hline \end{array}$$

e.
$$\begin{array}{r} 90 \\ +\ 68 \\ 7 \\ \hline \end{array}$$

3.

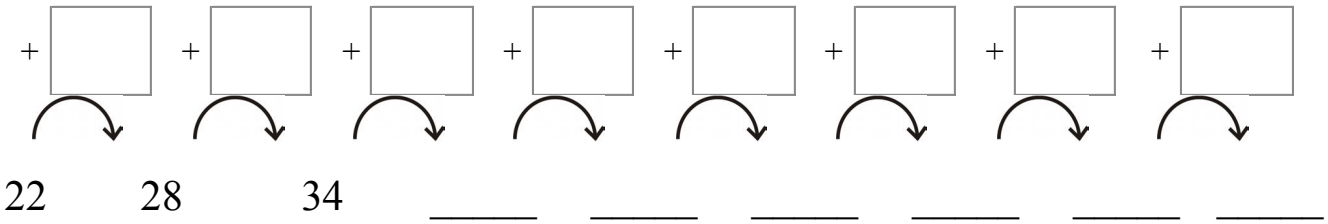

Figure out the pattern and continue it!

4. Subtract.

a. 33 − 9 = _____	**b.** 61 − 6 = _____	**c.** 75 − 8 = _____

5. Solve the word problems. Write number sentences, not just the answers.

a. Joy has 17 tomato plants, 30 green bean plants, and 6 pepper plants in her garden. How many plants does she have in total?

b. A very hungry grasshopper came along and ate 5 of her plants! How many plants does she have left?

Sample worksheet from
www.mathmammoth.com