Equivalent Fractions 1

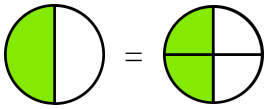

If you eat half of a pizza, or 2/4 of a pizza, you have eaten the same amount. The two fractions are ***equivalent***.

We can write an equal sign between them: $\frac{1}{2} = \frac{2}{4}$.

$\frac{1}{2} = \frac{2}{4}$

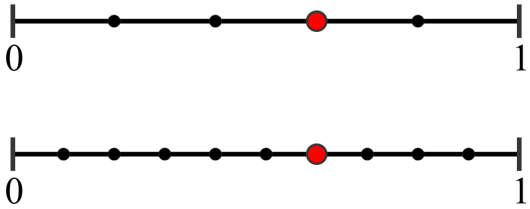

The dot for $\frac{3}{5}$ is in the same place on the number line as the dot for $\frac{6}{10}$. Again, the two fractions are *equivalent*. We can write $\frac{3}{5} = \frac{6}{10}$.

1.

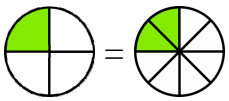

Write the equivalent fractions.

a.

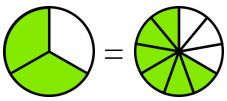

$\frac{\square}{\square} = \frac{\square}{\square}$

b. $\frac{\square}{\square} = \frac{\square}{\square}$

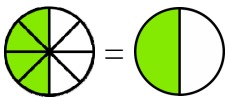

c. =

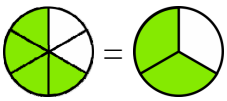

d. =

e.

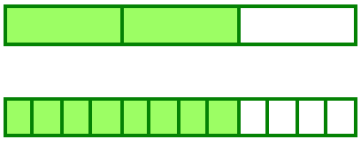

$\frac{\square}{\square} = \frac{\square}{\square}$

f.

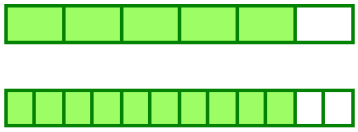

$\frac{\square}{\square} = \frac{\square}{\square}$

2.

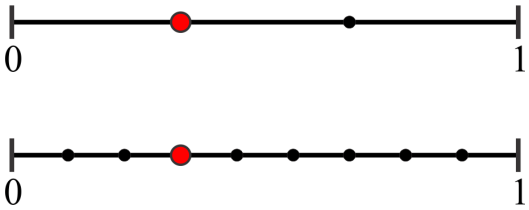

Write the equivalent fractions.

a.

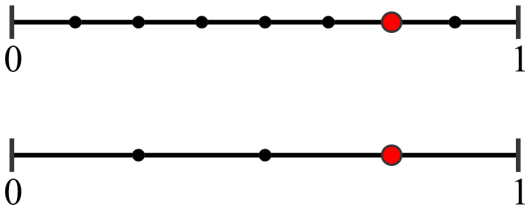

$\frac{\square}{\square} = \frac{\square}{\square}$

b. $\frac{\square}{\square} = \frac{\square}{\square}$

Sample worksheet from
www.mathmammoth.com