Five and Ten Cent Coins

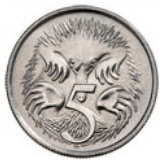

This is a five cent coin. It can be written “5 c”.

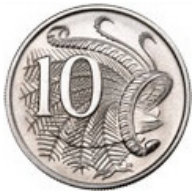

This is a ten cent coin. It can be written “10 c”.

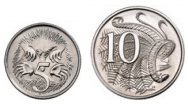

In the exercises we use small pictures of these coins. The 5 c coin is the smallest, and the 10 c coin is largest. They are both silver coloured.

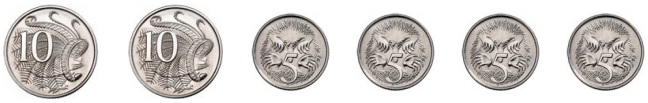

Count up →

10 c 20 c 25 c 30 c 35 c 40 c

To find the total value, add the cent values. It's called counting up. Start counting with the coins of the largest value.

The total on the left is 40 c.

1. Count and write the total amount in cents.

a.

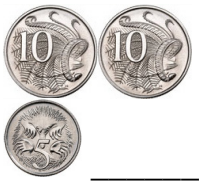

_____ cents

b.

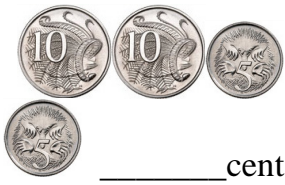

_____cents

c.

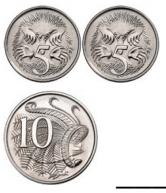

_____cents

d.

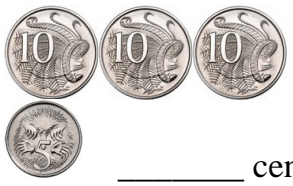

_____ cents

e.

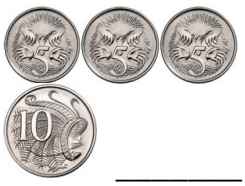

_____ cents

f.

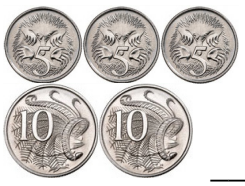

_____cents

g.

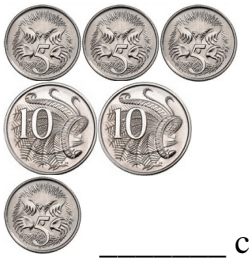

_____ cents

h.

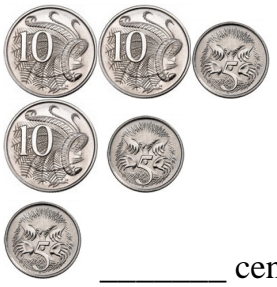

_____ cents

i.

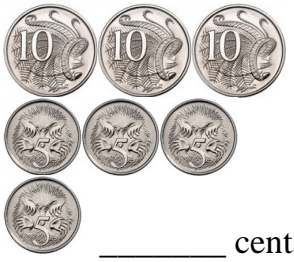

_____ cents

Sample worksheet from
www.mathmammoth.com

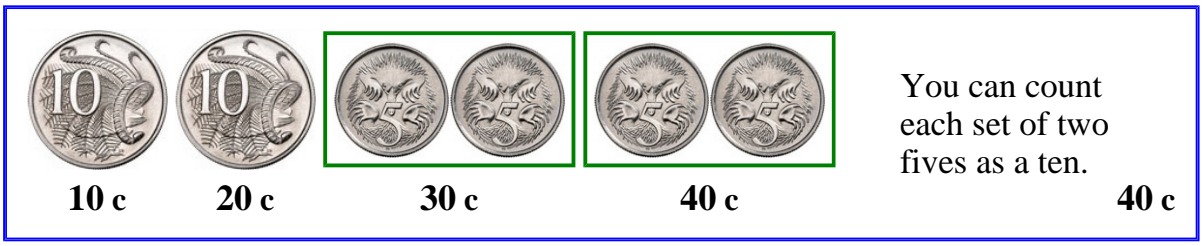

2. Count and write the total amount in cents; especially notice all of the fives.

a. 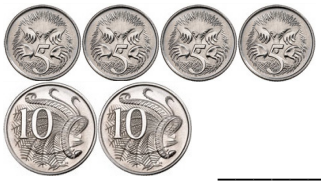 _____ cents	**b.** 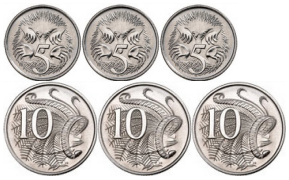 _____ cents
c. 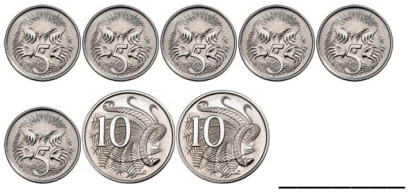 _____ cents	**d.** 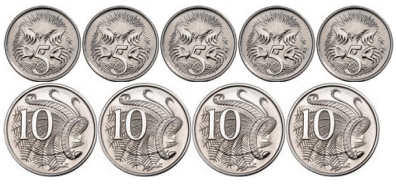 _____ cents

3. Make these amounts of money in different ways using five cent, and ten cent coins. You can use real money or draw silver circles with 5, and 10 on them.

a. 80 cents	**b.** 60 cents	**c.** 100 cents
d. 75 cents	**e.** 35 cents	**f.** 55 cents

Sample worksheet from
www.mathmammoth.com